UNIVERSITY OF CAMBRIDGE INTERNATIONAL EXAMINATIONS
International General Certificate of Secondary Education

CANDIDATE NAME	

CENTRE NUMBER						CANDIDATE NUMBER				

PHYSICAL SCIENCE **0652/62**

Paper 6 Alternative to Practical **October/November 2012**

1 hour

Candidates answer on the Question Paper.

No Additional Materials are required.

READ THESE INSTRUCTIONS FIRST

Write your Centre number, candidate number and name on all the work you hand in.
Write in dark blue or black pen.
You may use a soft pencil for any diagrams or graphs.
Do not use staples, paper clips, highlighters, glue or correction fluid.
DO **NOT** WRITE IN ANY BARCODES.

Answer **all** questions.

At the end of the examination, fasten all your work securely together.
The number of marks is given in brackets [ ] at the end of each question or part question.

For Examiner's Use	
1	
2	
3	
4	
5	
6	
Total	

This document consists of **19** printed pages and **1** blank page.

© UCLES 2012

UNIVERSITY of CAMBRIDGE International Examinations

https://xtremepape.rs/

For Examiner's Use

1

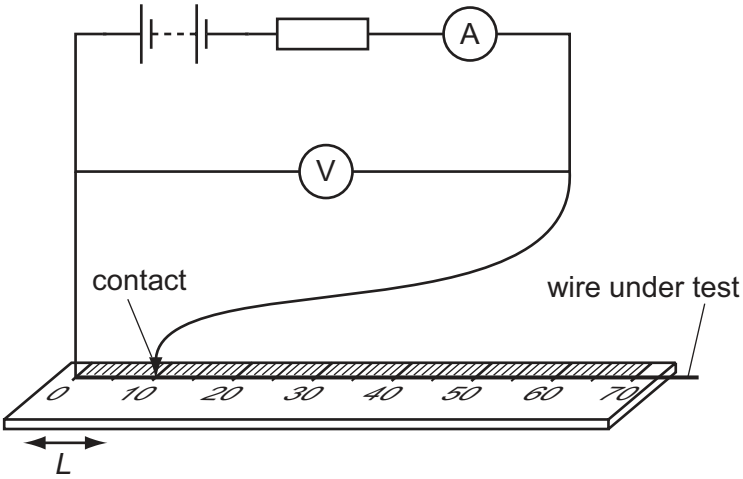

Fig. 1.1

A student is doing an experiment to find an accurate value for the electrical resistance of a piece of wire.

He is using the apparatus shown in Fig. 1.1. To complete the circuit, the student places the contact at a point on the wire under test. The voltmeter shows the potential drop across the wire and the ammeter shows the current passing through it.

- he closes the switch and places the contact on the wire at the 10 cm mark
- he records the ammeter and voltmeter readings in Table 1.1
- he places the contact at a different place on the wire and records the new ammeter and voltmeter readings
- he repeats this until he has five sets of readings

Table 1.1

length L / cm	current, I / A	potential drop, V / V	resistance, R_L / ohms	resistance of 100 cm of wire / ohms
10	0.81	0.36	0.44	4.40
25	0.65	0.73	1.12	4.48
40				
60				
70	0.39	1.20	3.07	4.39

(a)

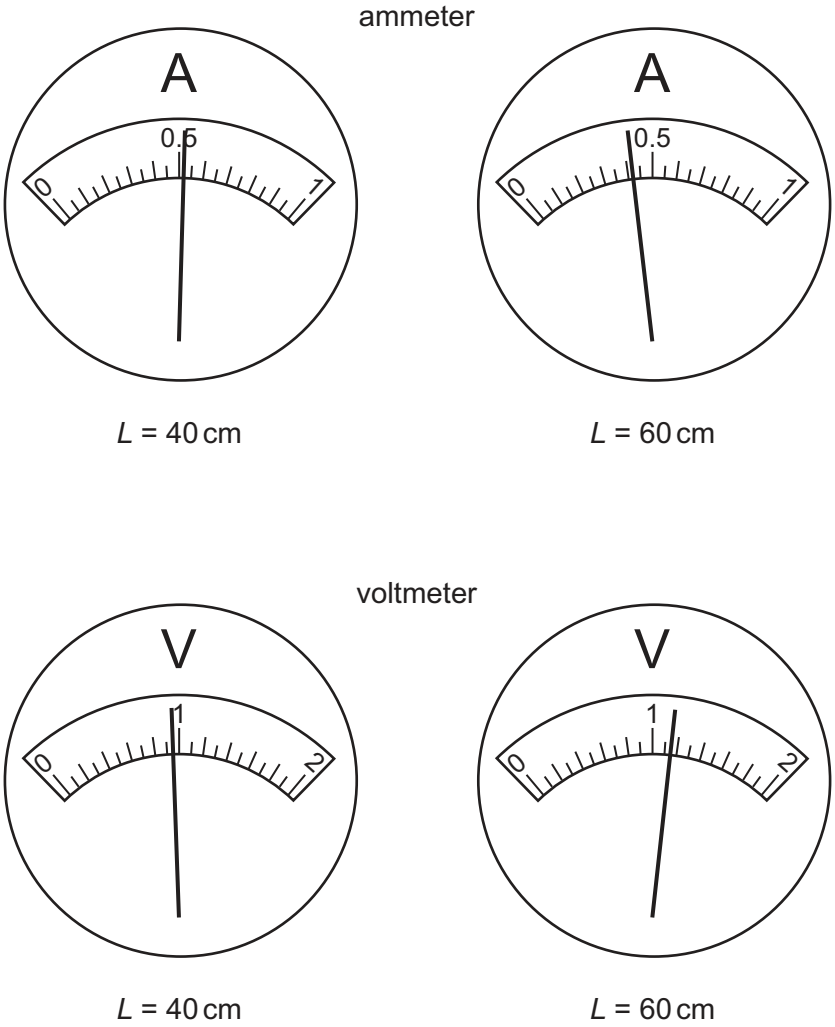

Fig. 1.2

(i) The ammeter and voltmeter readings using 40 cm and 60 cm of wire are shown in Fig. 1.2. Read the meters and record the values in Table 1.1. [4]

https://xtremepape.rs/

For Examiner's Use

(ii) Use the formula $R_L = \frac{V}{I}$ to calculate the values of the resistance R_L for 40 cm and 60 cm of the wire.

Show your working in the space below.

Record your answers in Table 1.1.

[2]

https://xtremepape.rs/

For Examiner's Use

(iii) Use the formula $\frac{R_L}{L} \times 100$ to calculate the resistance of 100 cm of the wire for the lengths 40 cm and 60 cm.

Show your working in the space below.

Record your answers in Table 1.1.

[2]

(b) Suggest **one** reason why the calculated values for the resistance of 100 cm of the wire are all slightly different.

.....

..... [1]

(c) How would you use the results of this experiment to find a more accurate value for the resistance of 100 cm of the wire?

.....

..... [1]

https://xtremepape.rs/

For Examiner's Use

2

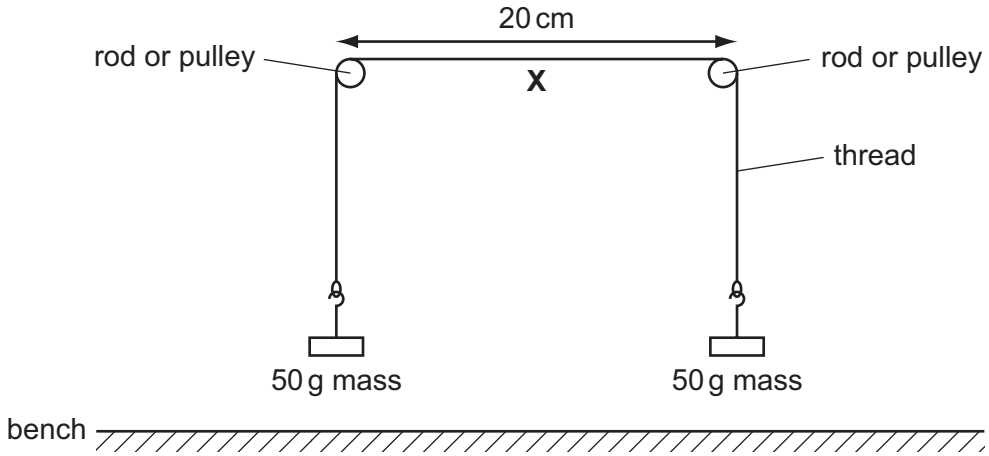

Fig. 2.1

A student is investigating forces acting at different angles. He is using the apparatus shown in Fig. 2.1.

- He hangs a 20 g mass, *m*, half way between the pulleys, at point **X**.

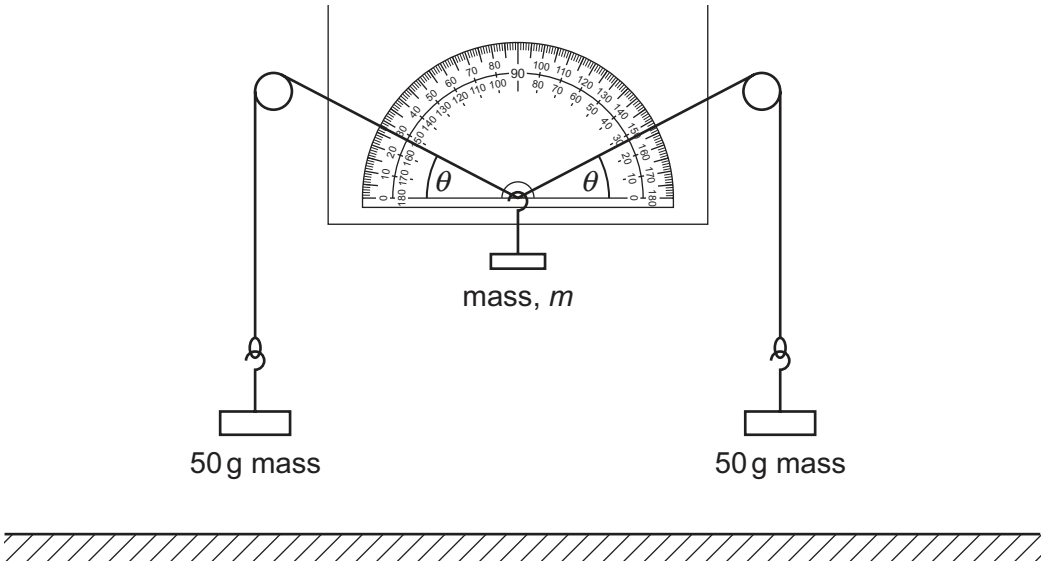

Fig. 2.2

- He places a protractor behind point **X** so that angle *θ* can be measured, as in Fig. 2.2.
- He measures angle *θ* and records it in Table 2.1.
- He repeats the experiment using masses of 40, 60 and 80 g for mass, *m*.

https://xtremepape.rs/

For Examiner's Use

Table 2.1

mass, m / g	angle θ / °	sine θ
0	0	0.00
20	11	0.19
40	22	0.37
60		
80		

(a)

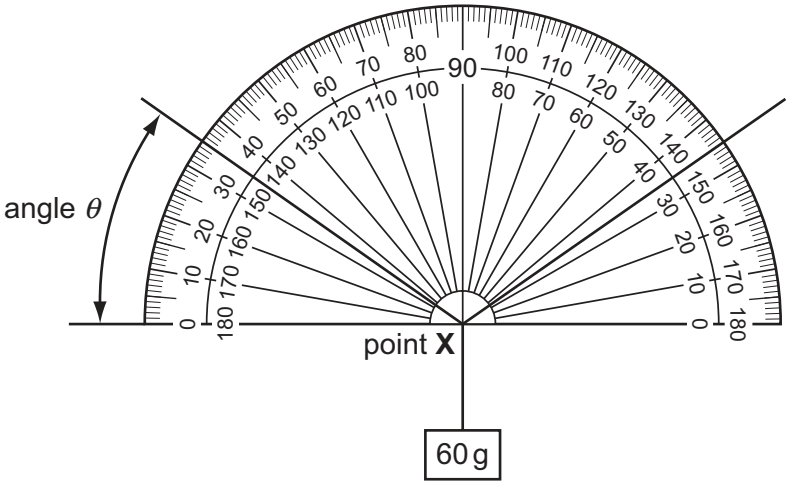

Fig. 2.3

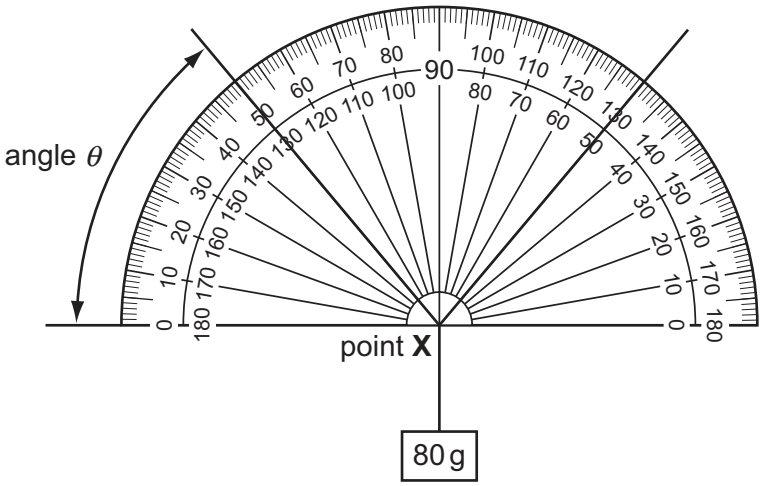

Fig. 2.4

(i) Fig. 2.3 and 2.4 show the angles at point **X** for the masses m = 60 g and m = 80 g.

For each diagram, read angle θ and record it in Table 2.1. [2]

https://xtremepape.rs/

For Examiner's Use

(ii) Use Table 2.2 to find the sines of the angles you have recorded in column 2 of Table 2.1.

Record them in column 3 Table 2.1. [2]

Table 2.2

angle θ / °	sine θ	angle θ / °	sine θ	angle θ / °	sine θ
0	0.00	35	0.57	70	0.94
5	0.09	40	0.64	75	0.97
10	0.17	45	0.71	80	0.98
15	0.26	50	0.77	85	1.00
20	0.34	55	0.82	90	1.00
25	0.42	60	0.87		
30	0.50	65	0.91		

(b)

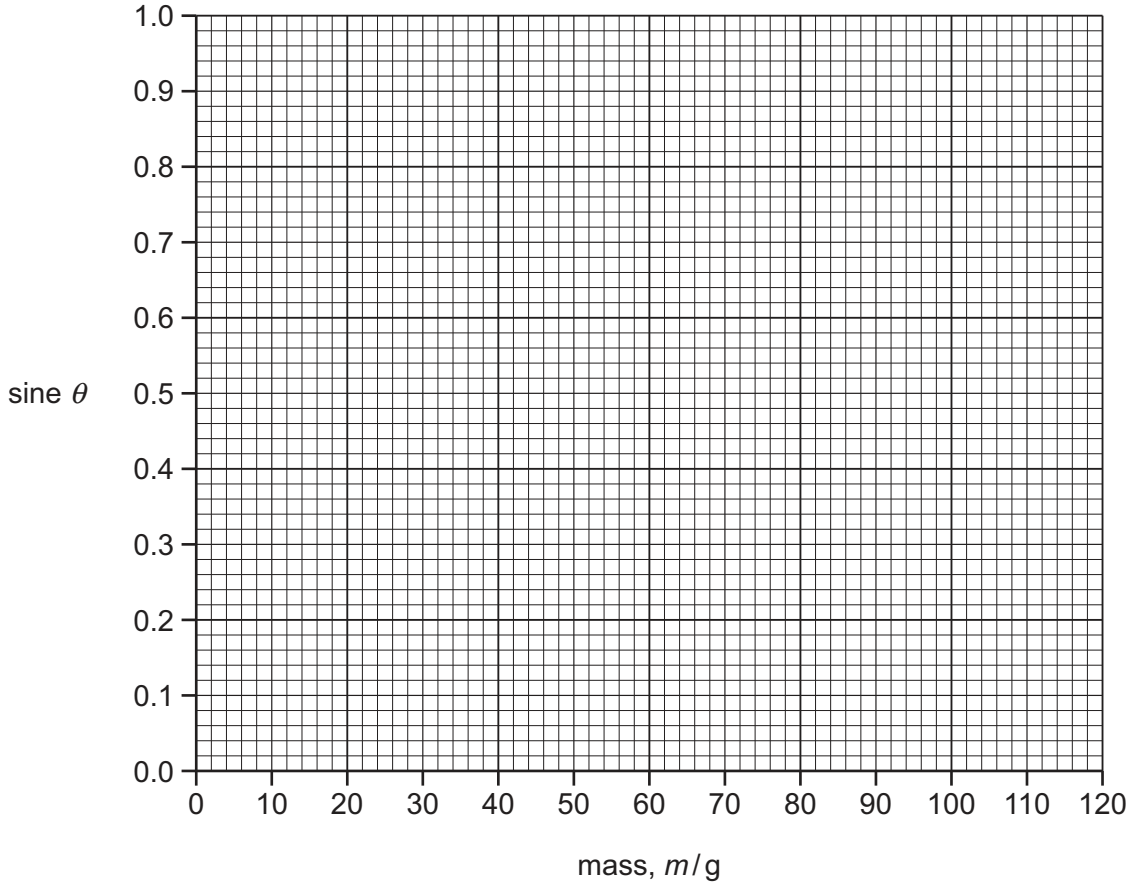

(i) Plot a graph of sine θ (vertical axis) against mass, m on the grid below.

Draw the best straight line. Extend it to the value of sine θ = 1.0.

[3]

https://xtremepape.rs/

For Examiner's Use

(ii) Read and record the value of mass, m, when sine θ = 1.0.

When sine θ = 1.0, mass m = ... g [1]

(iii) In theory, m, from **(b)(ii)** should equal the sum of the two masses on the ends of the thread (= 100 g). In practice it is rarely equal to the sum of the two masses.

Suggest another force, acting in the apparatus, which could cause the difference.

.....

..... [1]

(c) Suggest how the results of this experiment will compare if the experiment is carried out on the surface of the Moon, where the acceleration due to gravity is much smaller than on Earth.

Explain your answer.

.....

.....

.....

..... [1]

https://xtremepape.rs/

For Examiner's Use

3 The science class is analysing **solid A** and aqueous **solution B**. **Solid A** is an element in the form of a grey powder. **Solution B** contains one cation and one anion, It is a yellow colour.

Complete Table 3.1 showing the tests **(a)** – **(d)**, observations and conclusions.

Table 3.1

test	observation	conclusion
(a) Place a spatula load of **solid A** in a test-tube. Add dilute hydrochloric acid. Test the gas with a lighted splint.	.... [2]	**Solid A** is a metal. The gas given off is ..... [1]
(b) To 2 cm^3 of **solution B** add 2 cm^3 of aqueous sodium hydroxide.	The yellow solution turns to a ..... precipitate. [1]	The cation in **solution B** is iron(III), Fe^{3+}.
(c)(i) To 10 cm^3 of **solution B** in a large test-tube add a spatula full of **solid A**. Stir the mixture and allow the solid to settle to the bottom.	The yellow solution turns to a ..... [1] colour.	The Fe^{3+} ions have been changed to Fe^{2+} ions.
(ii) Filter the mixture from **(c)(i)**. To 2 cm^3 of the filtrate add 2 cm^3 of aqueous sodium hydroxide.	A precipitate is formed which has a ..... [1] colour.	The name of the precipitate is .... [1]
(d) To 2 cm^3 of **solution B** add dilute nitric acid then aqueous silver nitrate.	.... [1]	**Solution B** contains the chloride ion.

(e) Suggest the identity of the metal in **solid A**. ..... [1]

(f) Write the formula of the compound in **solution B**.

..... [1]

https://xtremepape.rs/

For Examiner's Use

4 The science class is studying chemical reactions that involve a change of temperature. The teacher carries out four experiments.

experiment 1

The teacher places 100 cm^3 of water in a beaker and finds its temperature using a thermometer. She adds 10 g of sodium hydroxide pellets and stirs until the pellets have dissolved, then she finds the new temperature.

(a)

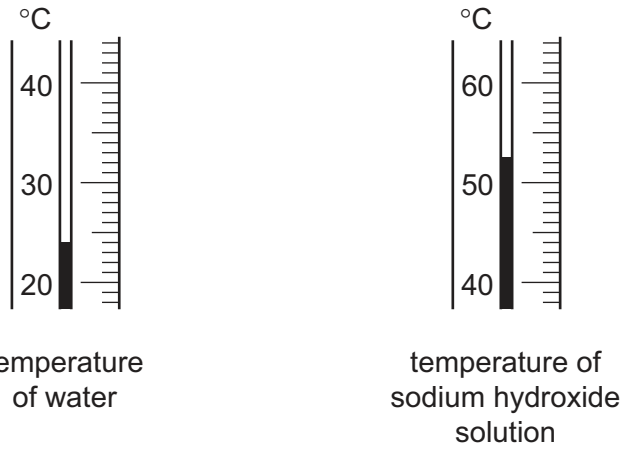

(i) The thermometer scales are shown in Fig. 4.1.

Read the temperatures and record them in Table 4.1. [2]

experiment 1

Fig. 4.1

Table 4.1

experiments 1 and 2	experiment 1	experiment 2
temperature of water / °C	**temperature of sodium hydroxide solution / °C**	**temperature of ammonium nitrate solution / °C**

https://xtremepape.rs/

For Examiner's Use

experiment 2

The teacher weighs out 10 g of ammonium nitrate crystals. She dissolves them in 100 cm^3 of water which has the same temperature as in **experiment 1**.

(ii)

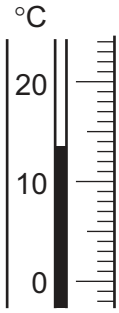

The thermometer scale in Fig. 4.2 shows the new temperature. Record it in Table 4.1. [1]

temperature of
ammonium nitrate solution

experiment 2

Fig. 4.2

(iii) Each time, use **one** word to state the type of reaction that occurs in **experiment 1** and **experiment 2**.

experiment 1 .....

experiment 2 ..... [2]

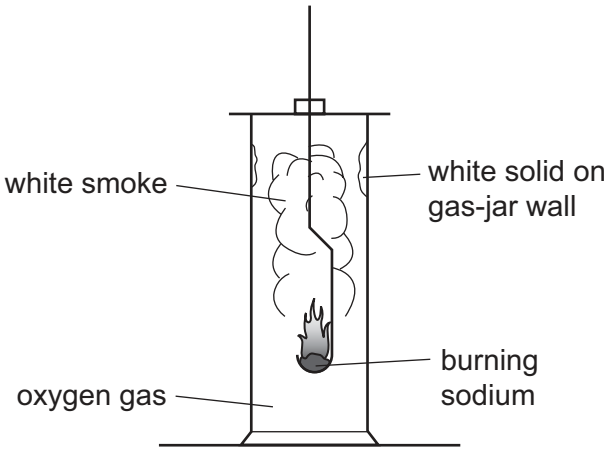

Fig. 4.3

experiment 3

The teacher places a piece of sodium in a steel spoon. She heats the spoon until the sodium ignites. Then she lowers the spoon into a gas-jar of oxygen.

A flame is seen, the gas-jar fills with white smoke and a white solid forms on the gas-jar wall. This is shown in Fig. 4.3.

https://xtremepape.rs/

For Examiner's Use

(b) The teacher says that during this reaction, bonds in oxygen are broken and bonds are formed in the white solid.

Give the names of these **two** types of bonds.

name of bonds in oxygen .....

name of bonds in white solid ..... [2]

experiment 4

A student mixes 25 cm^3 of sodium hydroxide solution with 25 cm^3 of dilute hydrochloric acid. She finds and records the temperatures of the alkali, the acid and the mixture.

(c)

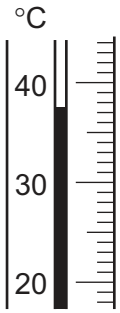

(i) Read the thermometer scale for the temperature of the mixture and record it in Table 4.2. [1]

temperature of mixture
of acid and alkali

experiment 4

Fig. 4.4

Table 4.2

temperature of sodium hydroxide solution / °C	21
temperature of hydrochloric acid / °C	22
temperature of mixture / °C	

https://xtremepape.rs/

For Examiner's Use

(ii) The student thinks that the rise in temperature is because covalent bonds have been formed during the reaction. One of the products of the reaction must contain these covalent bonds.

Explain how covalent bonds are formed. You may draw a diagram to illustrate your answer.

.....

.....

..... [2]

https://xtremepape.rs/

For Examiner's Use

5

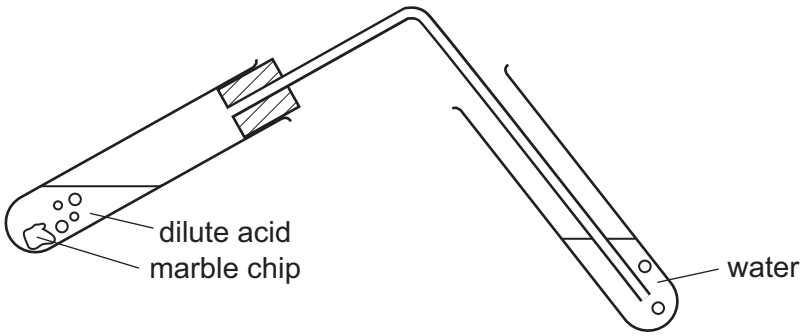

Fig. 5.1

A student wants to find out how the change of temperature of dilute acid affects the rate of reaction. She uses ethanoic acid and a marble chip in the apparatus shown in Fig. 5.1. Bubbles of carbon dioxide are seen in the tube of water.

- she takes the temperature of the dilute acid
- she places a marble chip in the test-tube, adds 20 cm^3 of the acid and replaces the delivery tube
- she starts the clock
- she makes a mark in Table 5.1 every time she sees a bubble coming out of the end of the tube
- after 20 seconds, she stops making the marks
- she warms a new sample of the acid to the next temperature and repeats the procedure

Table 5.1 shows the number of bubbles that the student sees in 20 s at each temperature.

Table 5.1

temperature / °C	bubbles given off in 20 s	number of bubbles in 20 s
18	/////	5
30	///////////////	
42	///////////////////////////	
49	//////////////////////////////////////	

Count the numbers of marks in each row of column 2 and complete column 3 in Table 5.1. [1]

https://xtremepape.rs/

For Examiner's Use

(b)

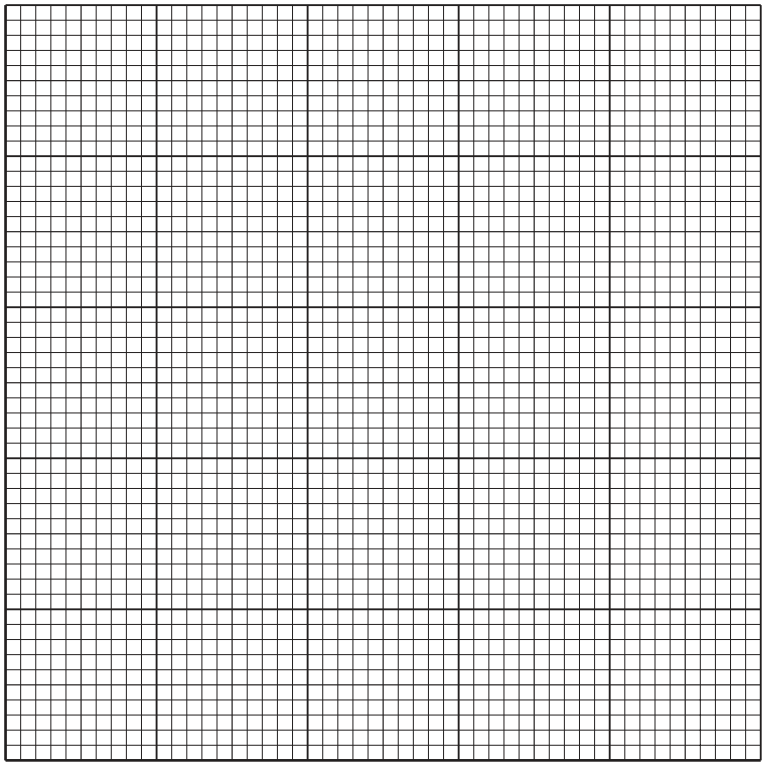

Plot a graph of number of bubbles (vertical axis) against temperature.

Draw a smooth curve. [3]

(c) **(i)** Suggest why it will be difficult for the student to use a higher temperature for this experiment.

.....

..... [1]

(ii) Explain, in terms of the behaviour of the reacting particles, why more carbon dioxide is given off when the temperature of the acid is raised.

.....

.....

..... [2]

https://xtremepape.rs/

For Examiner's Use

(d) **(i)** The student adds some limewater to the water through which the gas has bubbled. The mixture turns milky.

Write a word equation for this reaction.

..... [2]

(ii) Explain why this reaction causes the limewater to turn milky.

.....

..... [1]

https://xtremepape.rs/

For Examiner's Use

6 **(a)** The science teacher is doing an experiment to find the density of ice. He has cooled all the apparatus and chemicals to a temperature of –5 °C in a freezer, to prevent the ice from melting.

He has made ice cubes in the freezer. He places 4 ice cubes in a weighed beaker and weighs the beaker.

(i)

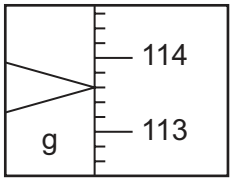

Fig. 6.1

Table 6.1

Fig. 6.1 shows the balance window. Read the scale to the nearest 0.1 g and record the mass in Table 6.1. [1]

mass of beaker + ice / g	
mass of beaker / g	75.8
mass of ice / g	

(ii) Calculate the mass of ice and complete Table 6.1.

[1]

https://xtremepape.rs/

For Examiner's Use

(b)

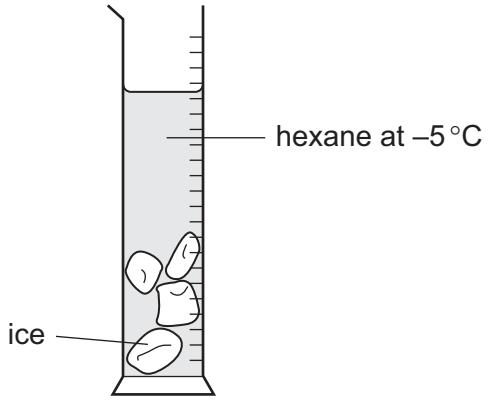

Fig. 6.2

The teacher pours 50 cm^3 of the hydrocarbon hexane, C_6H_{14}, into a 100 cm^3 measuring cylinder. Then he adds the ice cubes. This is shown in Fig. 6.2.

(i)

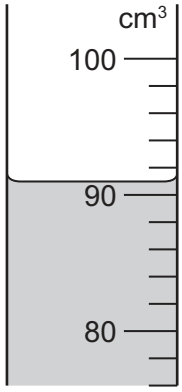

Fig. 6.3

Table 6.2

Fig. 6.3 shows the scale of the measuring cylinder after the ice cubes have been added to the hexane.

Read the scale to the nearest 1 cm^3 and record the total volume in Table 6.2. [1]

volume of hexane + ice / cm^3	
volume of hexane / cm^3	50
volume of ice / cm^3	

(ii) Calculate the volume of the ice and complete Table 6.2.

[1]

https://xtremepape.rs/

For Examiner's Use

(c) Use data from Table 6.1 and Table 6.2 to calculate the density of ice in g/cm^3.

density of ice = ... g/cm^3 [2]

(d) State **two** properties of hexane that make it a suitable liquid to use in this experiment. Fig. 6.2 will help you to do this.

1 .....

2 ..... [2]

(e)

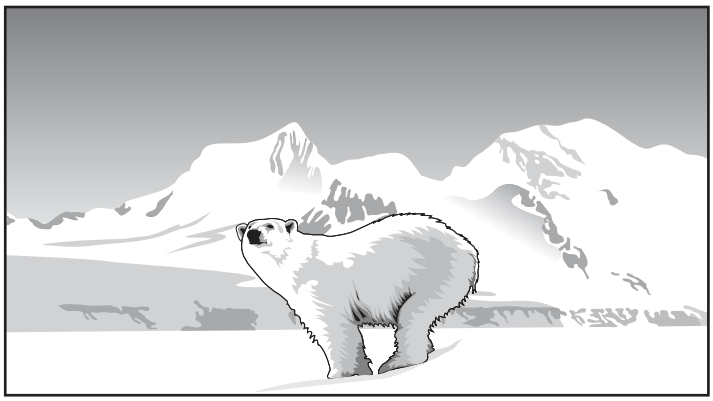

Fig. 6.4

Fig. 6.4 shows a polar bear.

(i) A large part of the Arctic Ocean around the North Pole is covered by ice. Explain why it is important for animals such as the polar bear that the density of ice is lower than the density of sea-water.

.....

..... [1]

(ii) Considering your answer to **(e)(i)**, how might global warming badly affect animals such as the polar bear?

.....

..... [1]

https://xtremepape.rs/

BLANK PAGE

Permission to reproduce items where third-party owned material protected by copyright is included has been sought and cleared where possible. Every reasonable effort has been made by the publisher (UCLES) to trace copyright holders, but if any items requiring clearance have unwittingly been included, the publisher will be pleased to make amends at the earliest possible opportunity.

University of Cambridge International Examinations is part of the Cambridge Assessment Group. Cambridge Assessment is the brand name of University of Cambridge Local Examinations Syndicate (UCLES), which is itself a department of the University of Cambridge.

© UCLES 2012

https://xtremepape.rs/